ANSWERS

Winter Addition

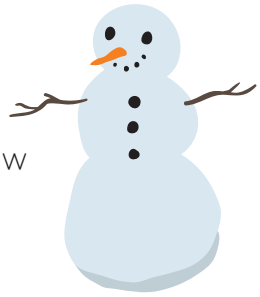

Look at the number of winter objects in the problems below and write the addition equation below it.

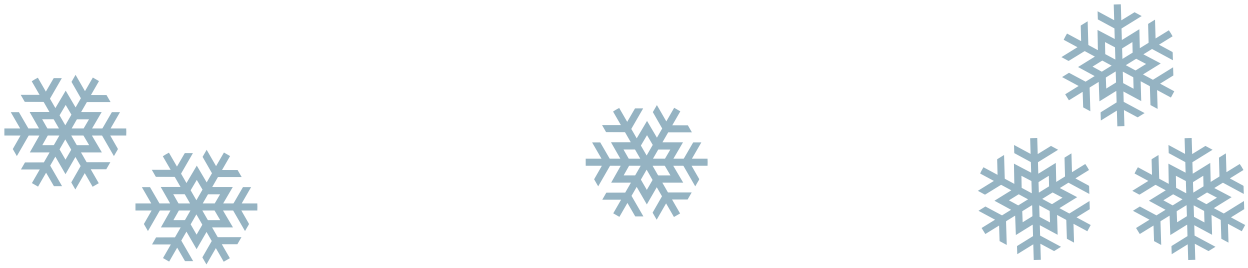

2 + 1 = 3

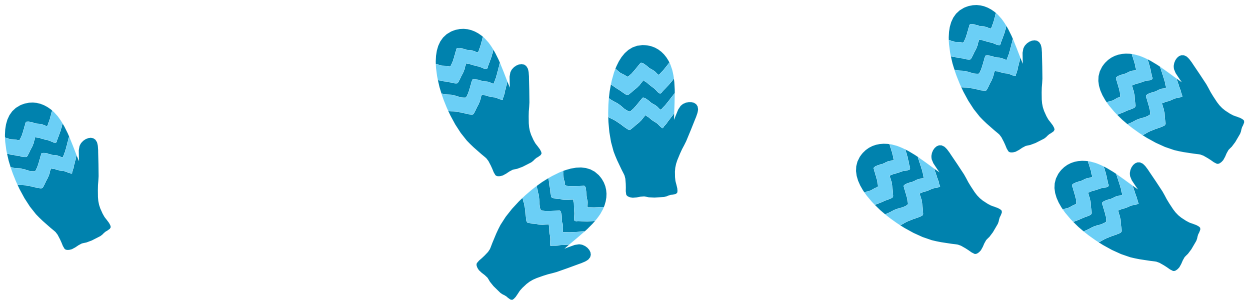

1 + 3 = 4

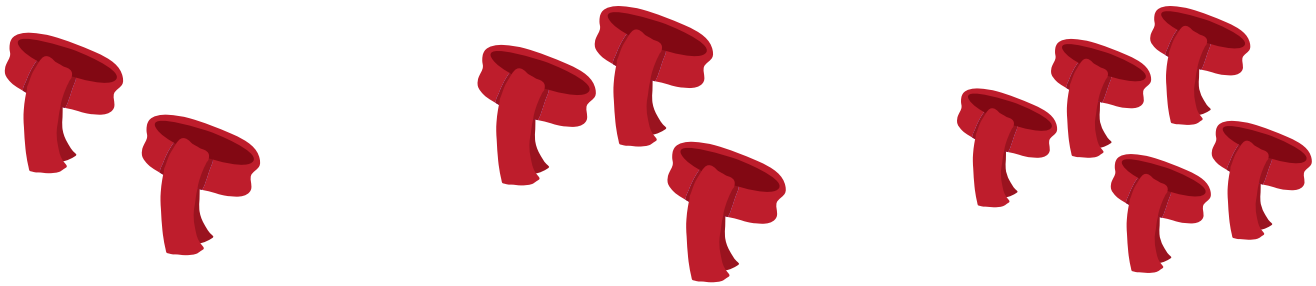

2 + 3 = 5